LUI | | | | | | | | | | School code | | | |

School name

Given name/s

Family name

Attach your barcode ID label here

Book ___ of ___ books used

External assessment 2023

Question and response book

Geography

Time allowed

- Planning time — 15 minutes
- Working time — 120 minutes

General instructions

- Answer all questions in this question and response book.
- Write using black or blue pen.
- QCAA-approved calculator permitted.
- Planning paper will not be marked.

Section 1 (31 marks)

- 5 short response questions

Section 2 (16 marks)

- 1 extended response question

Clear zone — margin trimmed off after completion of assessment

Queensland Government | QCAA Queensland Curriculum & Assessment Authority

DO NOT WRITE ON THIS PAGE

THIS PAGE WILL NOT BE MARKED

Section 1

Instructions

- If you need more space for a response, use the additional pages at the back of this book.
  - On the additional pages, write the question number you are responding to.
  - Cancel any incorrect response by ruling a single diagonal line through your work.
  - Write the page number of your alternative/additional response, i.e. See page …
  - If you do not do this, your original response will be marked.
- This section has five questions and is worth 31 marks.

DO NOT WRITE ON THIS PAGE

THIS PAGE WILL NOT BE MARKED

Do not write outside this box.

QUESTION 1

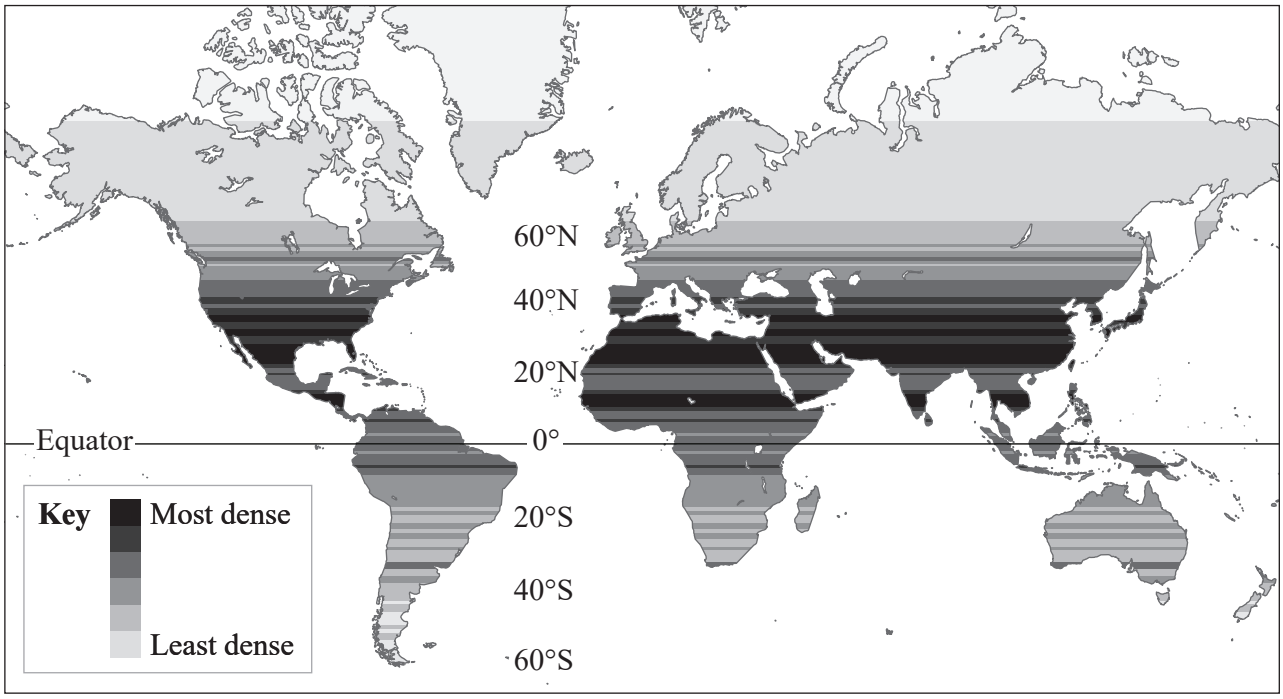

(5 marks)

Describe the population distribution shown in the map and suggest two reasons for the pattern — one for a zone of high population density and one for a zone of low population density.

World population density by latitude

Do not write outside this box.

Do not write outside this box.

QUESTION 2

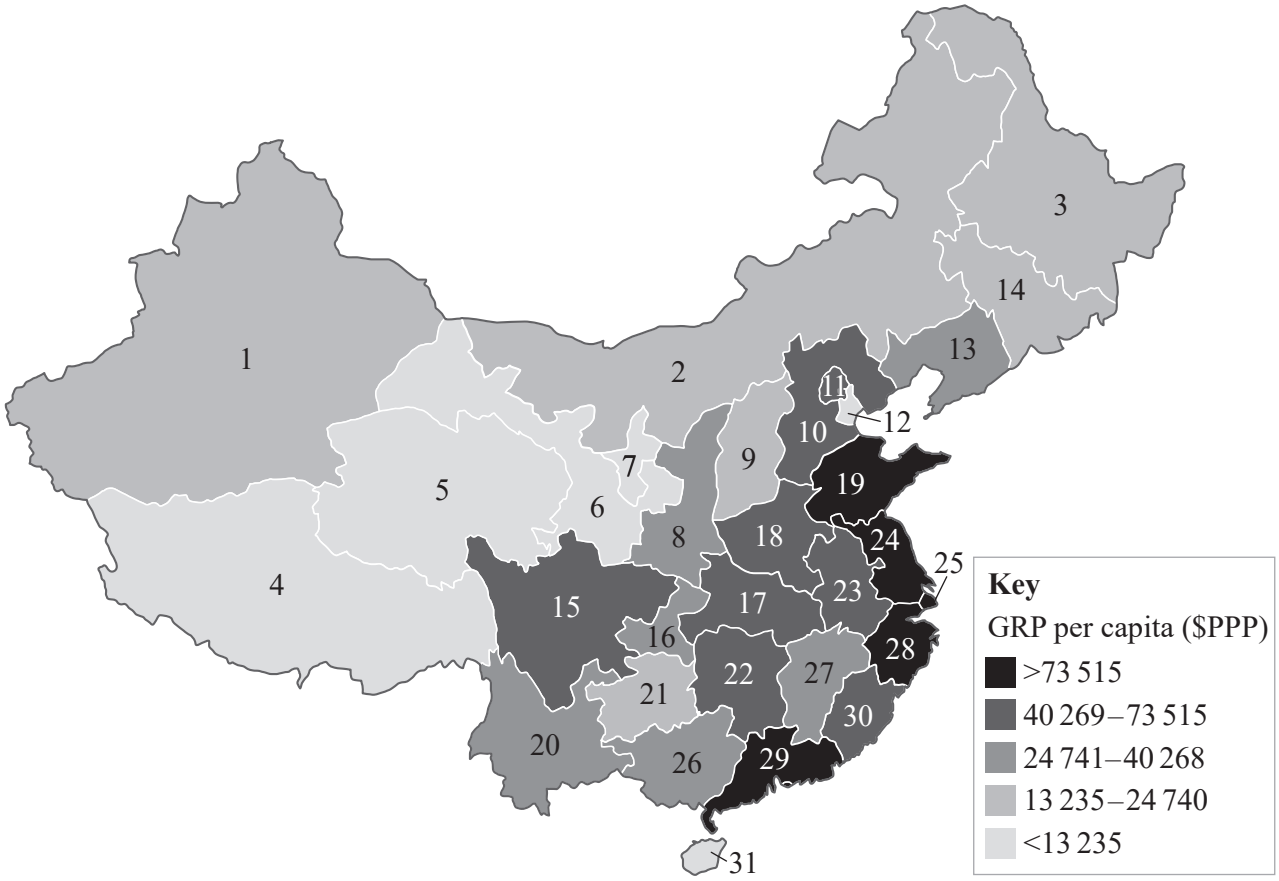

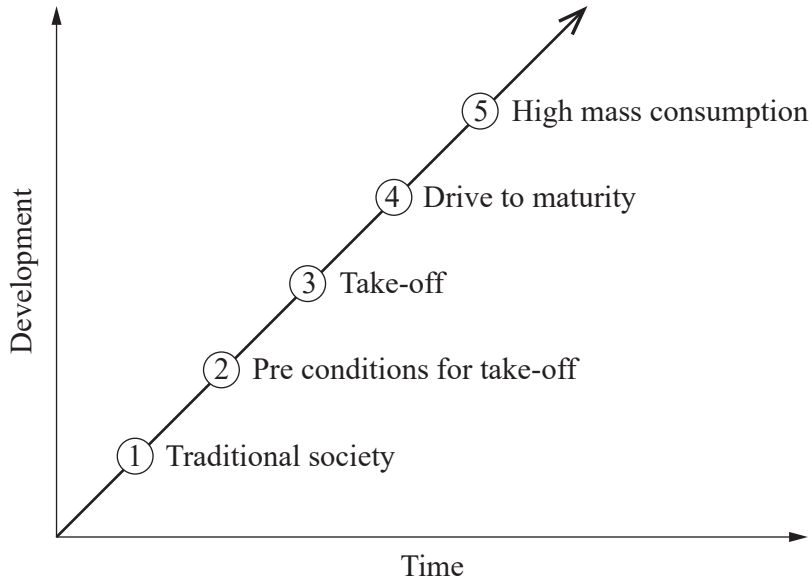

(6 marks)

How could gross regional product (GRP) in China be used to explain Rostow's Stages of Growth Model? Provide an example for each stage from the map to support your explanation.

GRP per capita for China's provinces, 2020

1	Xinjiang	12	Tianjin	23	Anhui
2	Inner Mongolia	13	Liaoning	24	Jiangsu
3	Heilongjiang	14	Jilin	25	Shanghai
4	Xizang	15	Sichuan	26	Guangxi
5	Qinghai	16	Chongqing	27	Jiangxi
6	Gansu	17	Hubei	28	Zhejiang
7	Ningxia	18	Henan	29	Guangdong
8	Shaanxi	19	Shandong	30	Fujian
9	Shanxi	20	Yunnan	31	Hainan
10	Hebei	21	Guizhou		
11	Beijing	22	Hunan		

Do not write outside this box.

Rostow's Stages of Growth Model

Do not write outside this box.

QUESTION 3 (5 marks)

Analyse the graphs and explain three challenges facing Japan in relation to natural population change. Provide evidence to support your response.

Japan, population by age 1970 and 2065 (projected)

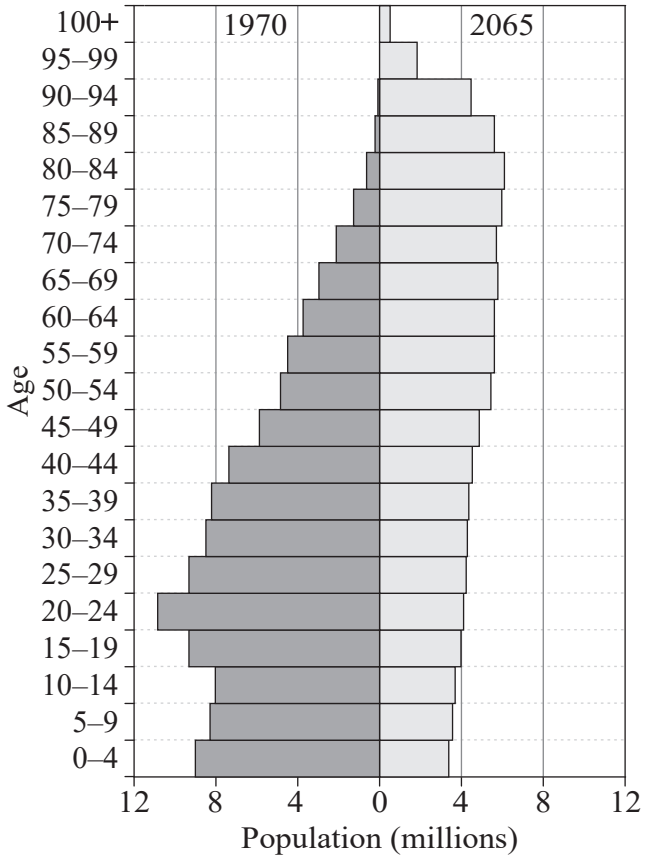

Japan, working age population (15–64 years) 1970–2065 (projected)

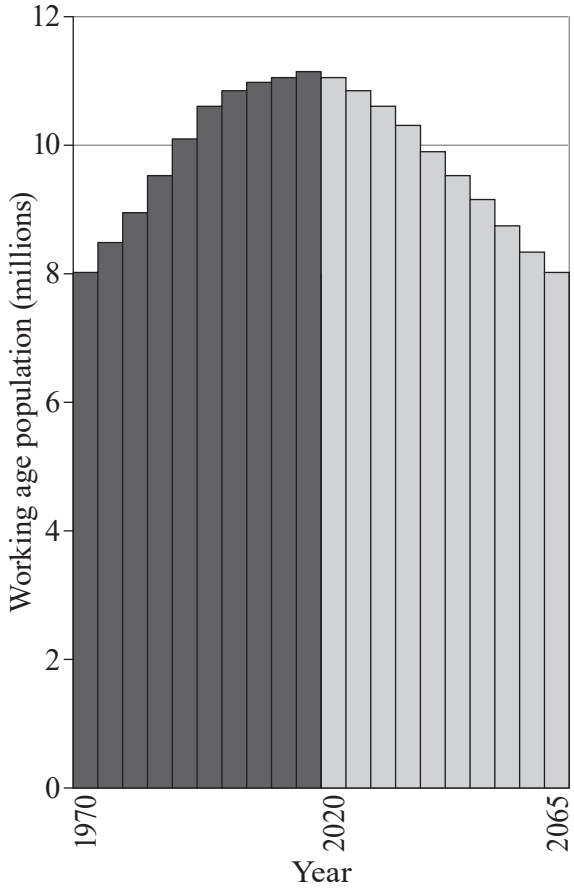

Japan, total fertility rate 1970–2065 (projected)

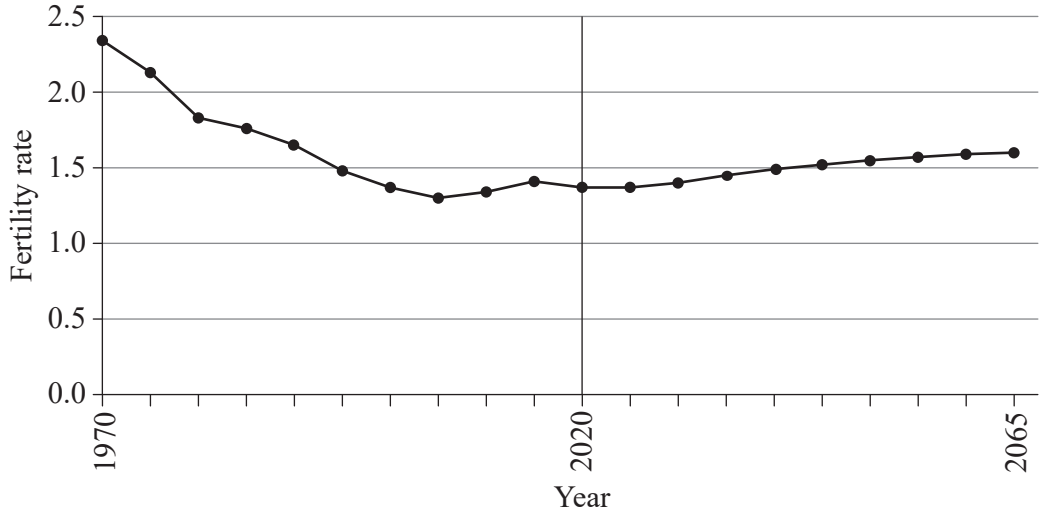

Do not write outside this box.

Do not write outside this box.

QUESTION 4 (11 marks)

a) Use the data in the table to construct a graph showing the old age dependency ratio (older persons per 100 working-age persons) for the selected countries. *[4 marks]*

Old age dependency ratio, selected countries, 2020–2075 (projected)

	2020	2025	2050	2075
Australia	28	31	42	48
China	18	20	47	59
Germany	36	41	58	61
India	11	13	22	32
Ireland	25	29	51	51
Italy	40	46	74	67
Japan	52	54	81	75

Do not write outside this box.

Note: If you make a mistake in the graph, cancel it by ruling a single diagonal line through your work and use the additional response space at the back of this question and response book.

Do not write outside this box.

b) Analyse the graph you constructed in Question 4a) to describe the trends evident. Provide a reason to explain the projected trend for Italy. *[5 marks]*

Do not write outside this box.

c) For a country other than Italy, explain a geographical challenge arising from the trend in projected old-age dependency. *[2 marks]*

Do not write outside this box.

QUESTION 5

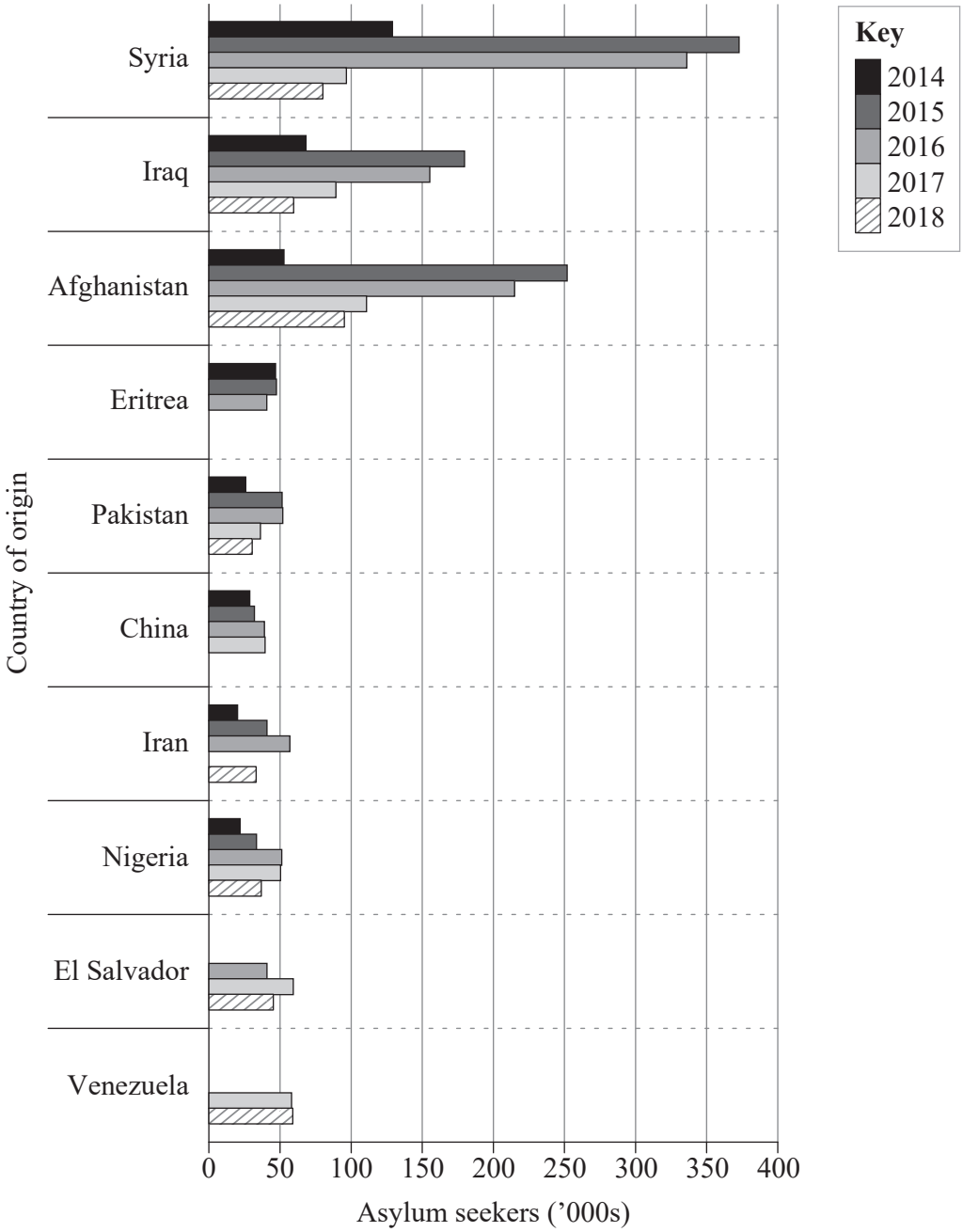

(4 marks)

Analyse the graph to describe the trends in the origin of asylum seekers from 2014 to 2018. Suggest a reason to explain the trend in one country and identify an impact of the trend for that country.

Top 10 asylum seeker countries of origin, 2014–2018

Do not write outside this box.

Do not write outside this box.

Section 2

Instructions

- Respond in paragraphs consisting of full sentences.
- This section has one question and is worth 16 marks.

QUESTION 6 (16 marks)

Analyse Stimulus 1–7 in the stimulus book to make inferences about a geographical challenge for Lagos. Apply your understanding from the analysis to generalise about the impacts of the identified challenge on people or place.

Do not write outside this box.

Do not write outside this box.

Do not write outside this box.

Do not write outside this box.

END OF PAPER

Do not write outside this box.

ADDITIONAL PAGE FOR STUDENT RESPONSES

Write the question number you are responding to.

Do not write outside this box.

ADDITIONAL PAGE FOR STUDENT RESPONSES

Write the question number you are responding to.

Do not write outside this box.

ADDITIONAL PAGE FOR STUDENT RESPONSES

Write the question number you are responding to.

Do not write outside this box.

References

Question 1

Rae, A 2022, 'Mapped: The world's population density by latitude', *Visual Capitalist*, 6 May, www.visualcapitalist.com/cp/mapped-the-worlds-population-density-by-latitude. CC-BY 4.0.

Question 2

Data derived from Wikipedia *List of Chinese administrative divisions by GDP per capita*, https://en.wikipedia.org/wiki/List_of_Chinese_administrative_divisions_by_GDP_per_capita. Creative Commons Attribution-ShareAlike Licence 4.0 (CC BY-SA 4.0).

Question 3

Data sourced from:

Government of Japan Cabinet Office 2020, 'Trend in Ageing Population and Projection for the Future', *Annual Report on the Ageing Society [Summary] FY 2020*, p. 3, www8.cao.go.jp/kourei/english/annualreport/index-wh.html.

United Nations Department of Economic and Social Affairs 2022, *World Population Prospects 2022*, https://population.un.org/wpp.

Question 4

Data adapted from: OECD 2023, *Old-age Dependency Ratio (indicator)*, https://data.oecd.org/pop/old-age-dependency-ratio.htm#indicator-chart.

Question 5

Data sourced from: Table 1.7 in OECD 2020, 'Recent developments in international migration movements and policies', *International Migration Outlook 2019*, www.oecd-ilibrary.org/sites/c3e35eec-en/1/2/1/index.html?itemId=/content/publication/c3e35eec-en&_csp_=5484c834d3b947b42e43a8aee995b48b&itemIGO=oecd&itemContentType=book.

© State of Queensland (QCAA) 2023

Licence: https://creativecommons.org/licenses/by/4.0 | Copyright notice: www.qcaa.qld.edu.au/copyright — lists the full terms and conditions, which specify certain exceptions to the licence. Third-party materials referenced above are excluded from this licence. | Attribution: © State of Queensland (QCAA) 2023

Clear zone — margin trimmed off after completion of assessment